Adı : .....
Soyadı: .....

1 . Sınıf
Matematik

Geometrik Şekiller
Köşe-Kenar-3

Boşlukları doldurunuz.

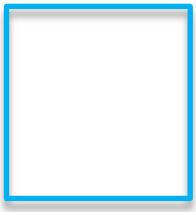

köşem vardır.

kenarım vardır.

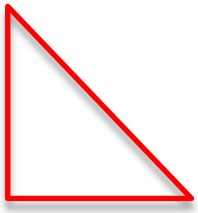

köşem vardır.

kenarım vardır.

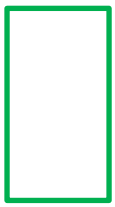

köşem vardır.

kenarım vardır.

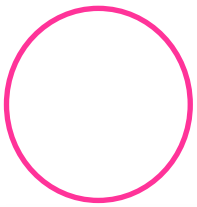

köşem vardır.

kenarım vardır.

Aynı şekilleri aynı renge boyayınız. Sayınız.

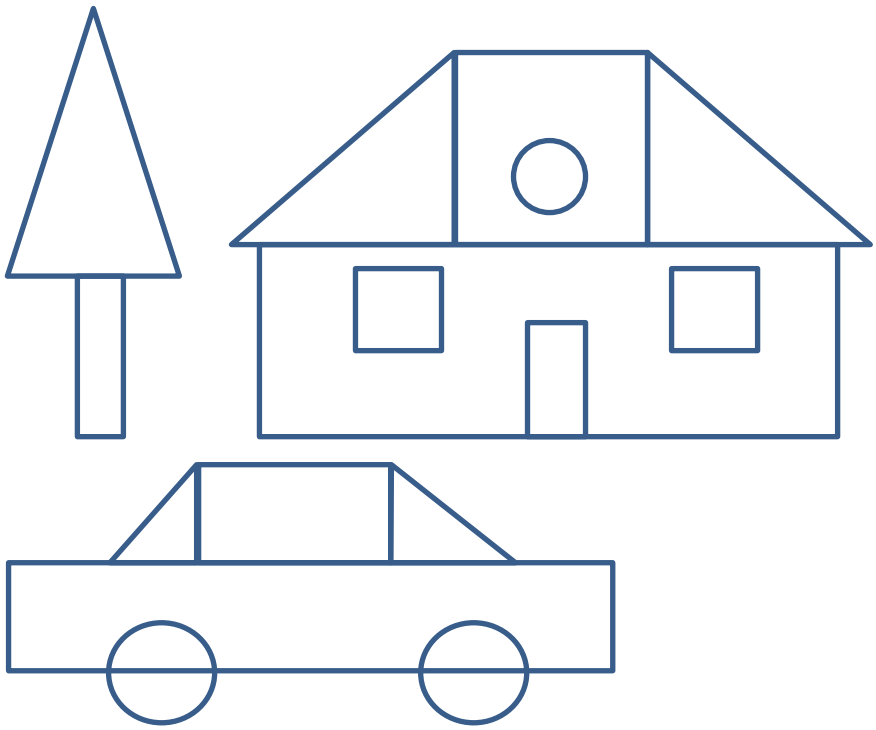

Kare

Üçgen

Çember

Dikdörtgen

Adı : .....
Soyadı: .....

1 . Sınıf
Matematik

Geometrik Şekiller
Köşe-Kenar-3

Örnekteki gibi şekiller çiziniz.

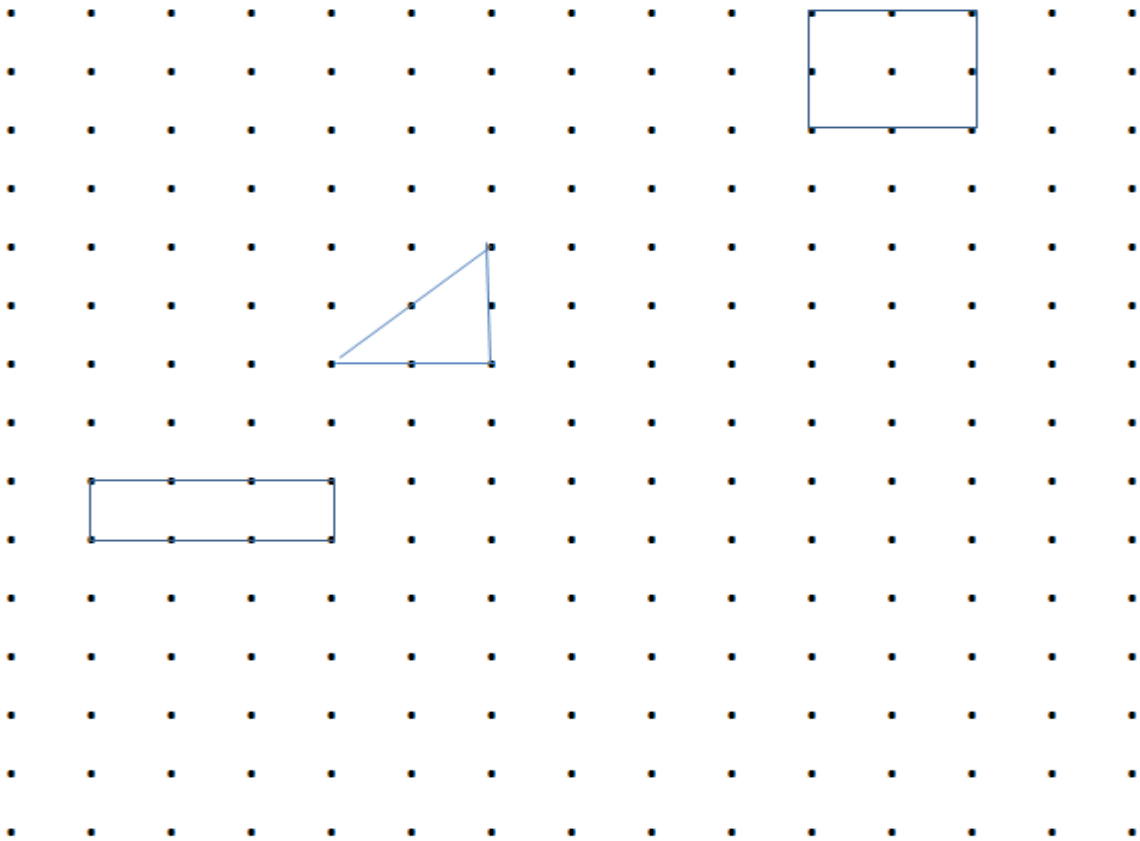

Eşleştirelim.

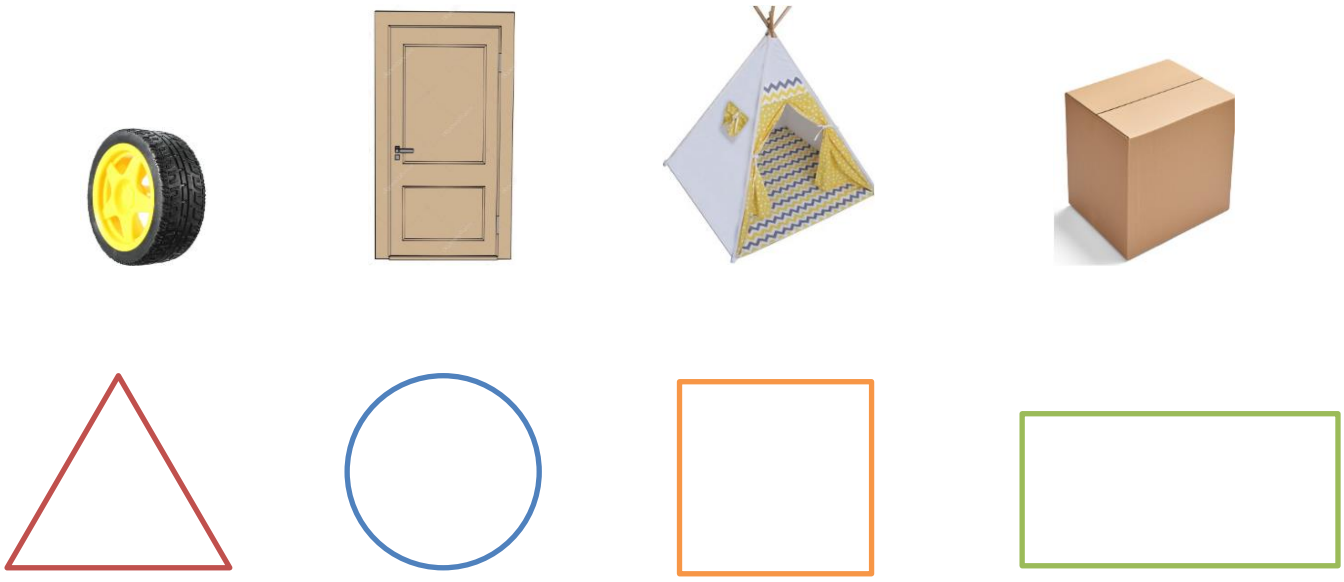

ALL RIGHTS COPYRIGHT RESERVED